Word to Numeric with Money

Name:

Write each dollar amount in numeric form.

1) Tiffany bought new clothes at the store and spent seventy-five dollars and sixty-nine cents. How would you write the amount she spent as a numeral?

2) To buy new uniforms for all its employees a company spent five hundred forty thousand, eight hundred ninety-three dollars and two cents. How would you write that cost as a number?

3) The cost to repair a bridge was eight hundred twenty-one thousand, nine hundred sixty dollars and twenty cents. How would you write the cost as a number?

4) Isabel read online that a cell phone bill was four thousand, nine hundred ninety-nine dollars and eleven cents. How would you write the bill amount as a number?

5) At her garage sale Robin made seven hundred ninety-two dollars and eighty-six cents. How would you write the amount she made in numeric form?

6) For Victor and his friends to go to the movies it cost them twenty dollars and eighty-four cents. How would you write the amount in numeric form?

7) Henry went on a shopping spree and spent five hundred sixty-seven dollars and eighty-one cents at the toy store. How would you write the amount he spent as a numeral?

8) Three years ago a school spent four hundred thirty-eight thousand, seven hundred sixty-nine dollars and seventy-nine cents building a brand new facility. How would you write the cost of the new facility in numeric form?

9) Last year the owner of a pizza store made ninety-two thousand, two hundred sixty-one dollars and fifty-three cents. How would you write that amount as a numeral?

10) At an appliance store for top of the line refrigerator it cost four thousand, nine hundred thirty-five dollars and seven cents. How would you write the refrigerators cost in numeric form?

11) Frank read in the newspaper that a comic had sold for ninety dollars and sixteen cents. How would you write the amount as a number?

12) George sold twenty-eight dollars and fifty-nine cents worth of chocolate for the school fundraiser. How would you write the amount he sold in numeric form?

Answers

1. _____
2. _____
3. _____
4. _____
5. _____
6. _____
7. _____
8. _____
9. _____
10. _____
11. _____
12. _____

1-10	92	83	75	67	58	50	42	33	25	17
11-12	8	0								

Word to Numeric with Money

Name: **Answer Key**

Write each dollar amount in numeric form.

1) Tiffany bought new clothes at the store and spent seventy-five dollars and sixty-nine cents. How would you write the amount she spent as a numeral?

2) To buy new uniforms for all its employees a company spent five hundred forty thousand, eight hundred ninety-three dollars and two cents. How would you write that cost as a number?

3) The cost to repair a bridge was eight hundred twenty-one thousand, nine hundred sixty dollars and twenty cents. How would you write the cost as a number?

4) Isabel read online that a cell phone bill was four thousand, nine hundred ninety-nine dollars and eleven cents. How would you write the bill amount as a number?

5) At her garage sale Robin made seven hundred ninety-two dollars and eighty-six cents. How would you write the amount she made in numeric form?

6) For Victor and his friends to go to the movies it cost them twenty dollars and eighty-four cents. How would you write the amount in numeric form?

7) Henry went on a shopping spree and spent five hundred sixty-seven dollars and eighty-one cents at the toy store. How would you write the amount he spent as a numeral?

8) Three years ago a school spent four hundred thirty-eight thousand, seven hundred sixty-nine dollars and seventy-nine cents building a brand new facility. How would you write the cost of the new facility in numeric form?

9) Last year the owner of a pizza store made ninety-two thousand, two hundred sixty-one dollars and fifty-three cents. How would you write that amount as a numeral?

10) At an appliance store for top of the line refrigerator it cost four thousand, nine hundred thirty-five dollars and seven cents. How would you write the refrigerators cost in numeric form?

11) Frank read in the newspaper that a comic had sold for ninety dollars and sixteen cents. How would you write the amount as a number?

12) George sold twenty-eight dollars and fifty-nine cents worth of chocolate for the school fundraiser. How would you write the amount he sold in numeric form?

Answers

1. **$75.69**
2. **$540,893.02**
3. **$821,960.20**
4. **$4,999.11**
5. **$792.86**
6. **$20.84**
7. **$567.81**
8. **$438,769.79**
9. **$92,261.53**
10. **$4,935.07**
11. **$90.16**
12. **$28.59**

1-10	92	83	75	67	58	50	42	33	25	17
11-12	8	0								

Word to Numeric with Money

Name:

Write each dollar amount in numeric form.

1) To buy new uniforms for all its employees a company spent five hundred ninety-nine thousand thirty-seven dollars and ninety-three cents. How would you write that cost as a number?

2) The cost to repair a bridge was three hundred two thousand ninety-five dollars and ninety-four cents. How would you write the cost as a number?

3) Amy's dad bought a new car that cost five thousand thirty-one dollars and four cents. How would you write the price of the car as a number?

4) At an appliance store for top of the line refrigerator it cost two thousand, two hundred twenty-eight dollars and sixty-five cents. How would you write the refrigerators cost in numeric form?

5) While house shopping Debby found a house for nineteen thousand, five hundred seventy-two dollars and seventy-seven cents. How would you write the cost of the house as a numeral?

6) Victor went on a shopping spree and spent four hundred thirty-five dollars and twenty-six cents at the toy store. How would you write the amount he spent as a numeral?

7) Kaleb bought a new TV on sale for four hundred thirty-nine dollars and sixty-six cents. How would you write the price of the TV as a numeral?

8) Last year an airline company earned four hundred one thousand, six hundred thirty-three dollars and fourteen cents in profit. How would you write their profit as a numeral?

9) Isabel's mom spent eight hundred ninety-four dollars and eighty-four cents on new school supplies for her and her sisters. How would you write the amount she spent in numeric form?

10) Last year the owner of a pizza store made eighty-seven thousand, eight hundred sixty-five dollars and sixty-one cents. How would you write that amount as a numeral?

11) Edward recycled the cans he had collected and earned himself twenty-six dollars and eighty cents. How would you write the amount he earned as a number?

12) A charity raised three thousand, eight hundred three dollars and fourteen cents during their 'fun run'. How would you write the amount they raised in numeric form?

Answers

1. _____
2. _____
3. _____
4. _____
5. _____
6. _____
7. _____
8. _____
9. _____
10. _____
11. _____
12. _____

1-10	92	83	75	67	58	50	42	33	25	17
11-12	8	0								

Write each dollar amount in numeric form.

1) To buy new uniforms for all its employees a company spent five hundred ninety-nine thousand thirty-seven dollars and ninety-three cents. How would you write that cost as a number?

2) The cost to repair a bridge was three hundred two thousand ninety-five dollars and ninety-four cents. How would you write the cost as a number?

3) Amy's dad bought a new car that cost five thousand thirty-one dollars and four cents. How would you write the price of the car as a number?

4) At an appliance store for top of the line refrigerator it cost two thousand, two hundred twenty-eight dollars and sixty-five cents. How would you write the refrigerators cost in numeric form?

5) While house shopping Debby found a house for nineteen thousand, five hundred seventy-two dollars and seventy-seven cents. How would you write the cost of the house as a numeral?

6) Victor went on a shopping spree and spent four hundred thirty-five dollars and twenty-six cents at the toy store. How would you write the amount he spent as a numeral?

7) Kaleb bought a new TV on sale for four hundred thirty-nine dollars and sixty-six cents. How would you write the price of the TV as a numeral?

8) Last year an airline company earned four hundred one thousand, six hundred thirty-three dollars and fourteen cents in profit. How would you write their profit as a numeral?

9) Isabel's mom spent eight hundred ninety-four dollars and eighty-four cents on new school supplies for her and her sisters. How would you write the amount she spent in numeric form?

10) Last year the owner of a pizza store made eighty-seven thousand, eight hundred sixty-five dollars and sixty-one cents. How would you write that amount as a numeral?

11) Edward recycled the cans he had collected and earned himself twenty-six dollars and eighty cents. How would you write the amount he earned as a number?

12) A charity raised three thousand, eight hundred three dollars and fourteen cents during their 'fun run'. How would you write the amount they raised in numeric form?

Answers

1. **$599,037.93**
2. **$302,095.94**
3. **$5,031.04**
4. **$2,228.65**
5. **$19,572.77**
6. **$435.26**
7. **$439.66**
8. **$401,633.14**
9. **$894.84**
10. **$87,865.61**
11. **$26.80**
12. **$3,803.14**

1-10	92	83	75	67	58	50	42	33	25	17
11-12	8	0								

Word to Numeric with Money

Name:

Write each dollar amount in numeric form.

1) Edward read in the newspaper that a comic had sold for fifty-four dollars and eighty-five cents. How would you write the amount as a number?

2) Adam went on a shopping spree and spent four hundred seventy-three dollars and thirty-seven cents at the toy store. How would you write the amount he spent as a numeral?

3) Mike bought a new TV on sale for two hundred twenty-four dollars and thirty-eight cents. How would you write the price of the TV as a numeral?

4) Faye bought new clothes at the store and spent fifteen dollars and five cents. How would you write the amount she spent as a numeral?

5) Last year the owner of a pizza store made twenty-four thousand, three hundred thirty-two dollars and forty-three cents. How would you write that amount as a numeral?

6) A charity raised seven thousand, nine hundred sixty-four dollars and sixty-six cents during their 'fun run'. How would you write the amount they raised in numeric form?

7) Isabel read online that a cell phone bill was seven thousand, one hundred ninety dollars and fifty-nine cents. How would you write the bill amount as a number?

8) Last year an airline company earned four hundred ninety-three thousand, three hundred twenty-five dollars and eighty-eight cents in profit. How would you write their profit as a numeral?

9) To buy new uniforms for all its employees a company spent eight hundred seventy-one thousand, five hundred fifty-four dollars and twenty-seven cents. How would you write that cost as a number?

10) Vanessa spent ninety-one dollars and sixty-four cents for new apps for her cell phone. How would you write the amount she spent as a numeral?

11) While house shopping Tiffany found a house for thirty-nine thousand, two hundred sixty-seven dollars and thirteen cents. How would you write the cost of the house as a numeral?

12) At her garage sale Amy made one hundred forty-two dollars and seventy-eight cents. How would you write the amount she made in numeric form?

Answers

1. _____
2. _____
3. _____
4. _____
5. _____
6. _____
7. _____
8. _____
9. _____
10. _____
11. _____
12. _____

1-10	92	83	75	67	58	50	42	33	25	17
11-12	8	0								

Word to Numeric with Money

Name: **Answer Key**

Write each dollar amount in numeric form.

1) Edward read in the newspaper that a comic had sold for fifty-four dollars and eighty-five cents. How would you write the amount as a number?

2) Adam went on a shopping spree and spent four hundred seventy-three dollars and thirty-seven cents at the toy store. How would you write the amount he spent as a numeral?

3) Mike bought a new TV on sale for two hundred twenty-four dollars and thirty-eight cents. How would you write the price of the TV as a numeral?

4) Faye bought new clothes at the store and spent fifteen dollars and five cents. How would you write the amount she spent as a numeral?

5) Last year the owner of a pizza store made twenty-four thousand, three hundred thirty-two dollars and forty-three cents. How would you write that amount as a numeral?

6) A charity raised seven thousand, nine hundred sixty-four dollars and sixty-six cents during their 'fun run'. How would you write the amount they raised in numeric form?

7) Isabel read online that a cell phone bill was seven thousand, one hundred ninety dollars and fifty-nine cents. How would you write the bill amount as a number?

8) Last year an airline company earned four hundred ninety-three thousand, three hundred twenty-five dollars and eighty-eight cents in profit. How would you write their profit as a numeral?

9) To buy new uniforms for all its employees a company spent eight hundred seventy-one thousand, five hundred fifty-four dollars and twenty-seven cents. How would you write that cost as a number?

10) Vanessa spent ninety-one dollars and sixty-four cents for new apps for her cell phone. How would you write the amount she spent as a numeral?

11) While house shopping Tiffany found a house for thirty-nine thousand, two hundred sixty-seven dollars and thirteen cents. How would you write the cost of the house as a numeral?

12) At her garage sale Amy made one hundred forty-two dollars and seventy-eight cents. How would you write the amount she made in numeric form?

Answers

1. **$54.85**
2. **$473.37**
3. **$224.38**
4. **$15.05**
5. **$24,332.43**
6. **$7,964.66**
7. **$7,190.59**
8. **$493,325.88**
9. **$871,554.27**
10. **$91.64**
11. **$39,267.13**
12. **$142.78**

1-10	92	83	75	67	58	50	42	33	25	17
11-12	8	0								

Word to Numeric with Money

Name:

Write each dollar amount in numeric form.

1) Carol's dad bought a new car that cost two thousand sixty-six dollars and sixty-one cents. How would you write the price of the car as a number?

2) To buy new uniforms for all its employees a company spent nine hundred fifty-five thousand, four hundred twenty-five dollars and sixty-two cents. How would you write that cost as a number?

3) Faye bought new clothes at the store and spent ninety-eight dollars and eighty cents. How would you write the amount she spent as a numeral?

4) At an appliance store for top of the line refrigerator it cost one thousand seventy dollars and forty-one cents. How would you write the refrigerators cost in numeric form?

5) John bought a new TV on sale for four hundred sixteen dollars and four cents. How would you write the price of the TV as a numeral?

6) Edward went on a shopping spree and spent six hundred ninety-seven dollars and thirty-seven cents at the toy store. How would you write the amount he spent as a numeral?

7) Last year the owner of a pizza store made ninety thousand, three hundred fifteen dollars and seventy-five cents. How would you write that amount as a numeral?

8) At her garage sale Paige made one hundred thirty-five dollars and sixty-five cents. How would you write the amount she made in numeric form?

9) The cost to repair a bridge was three hundred forty-one thousand ninety-eight dollars and twenty-two cents. How would you write the cost as a number?

10) Sam read in the newspaper that a comic had sold for thirteen dollars and seventy-one cents. How would you write the amount as a number?

11) Adam recycled the cans he had collected and earned himself twelve dollars and sixteen cents. How would you write the amount he earned as a number?

12) While house shopping Vanessa found a house for fifteen thousand, six hundred fifty-seven dollars and thirty-three cents. How would you write the cost of the house as a numeral?

Answers

1. _____
2. _____
3. _____
4. _____
5. _____
6. _____
7. _____
8. _____
9. _____
10. _____
11. _____
12. _____

1-10	92	83	75	67	58	50	42	33	25	17
11-12	8	0								

Word to Numeric with Money

Name: **Answer Key**

Write each dollar amount in numeric form.

1) Carol's dad bought a new car that cost two thousand sixty-six dollars and sixty-one cents. How would you write the price of the car as a number?

2) To buy new uniforms for all its employees a company spent nine hundred fifty-five thousand, four hundred twenty-five dollars and sixty-two cents. How would you write that cost as a number?

3) Faye bought new clothes at the store and spent ninety-eight dollars and eighty cents. How would you write the amount she spent as a numeral?

4) At an appliance store for top of the line refrigerator it cost one thousand seventy dollars and forty-one cents. How would you write the refrigerators cost in numeric form?

5) John bought a new TV on sale for four hundred sixteen dollars and four cents. How would you write the price of the TV as a numeral?

6) Edward went on a shopping spree and spent six hundred ninety-seven dollars and thirty-seven cents at the toy store. How would you write the amount he spent as a numeral?

7) Last year the owner of a pizza store made ninety thousand, three hundred fifteen dollars and seventy-five cents. How would you write that amount as a numeral?

8) At her garage sale Paige made one hundred thirty-five dollars and sixty-five cents. How would you write the amount she made in numeric form?

9) The cost to repair a bridge was three hundred forty-one thousand ninety-eight dollars and twenty-two cents. How would you write the cost as a number?

10) Sam read in the newspaper that a comic had sold for thirteen dollars and seventy-one cents. How would you write the amount as a number?

11) Adam recycled the cans he had collected and earned himself twelve dollars and sixteen cents. How would you write the amount he earned as a number?

12) While house shopping Vanessa found a house for fifteen thousand, six hundred fifty-seven dollars and thirty-three cents. How would you write the cost of the house as a numeral?

Answers

1. **$2,066.61**
2. **$955,425.62**
3. **$98.80**
4. **$1,070.41**
5. **$416.04**
6. **$697.37**
7. **$90,315.75**
8. **$135.65**
9. **$341,098.22**
10. **$13.71**
11. **$12.16**
12. **$15,657.33**

1-10	92	83	75	67	58	50	42	33	25	17
11-12	8	0								

Word to Numeric with Money

Name:

Write each dollar amount in numeric form.

1) Three years ago a school spent nine hundred eight thousand, five hundred sixty-four dollars and twenty-one cents building a brand new facility. How would you write the cost of the new facility in numeric form?

2) Last year an airline company earned four hundred thirty-seven thousand, eight hundred sixty dollars and twenty-one cents in profit. How would you write their profit as a numeral?

3) At an appliance store for top of the line refrigerator it cost two thousand, eight hundred sixty-nine dollars and sixteen cents. How would you write the refrigerators cost in numeric form?

4) The cost to repair a bridge was six hundred twenty thousand eleven dollars and eighty-seven cents. How would you write the cost as a number?

5) At her garage sale Isabel made four hundred seventy-six dollars and thirty cents. How would you write the amount she made in numeric form?

6) For Luke and his friends to go to the movies it cost them twenty-five dollars and twenty cents. How would you write the amount in numeric form?

7) A charity raised two thousand, nine hundred ninety-six dollars and twenty-eight cents during their 'fun run'. How would you write the amount they raised in numeric form?

8) Jerry sold ninety-seven dollars and forty-five cents worth of chocolate for the school fundraiser. How would you write the amount he sold in numeric form?

9) Haley's dad bought a new car that cost three thousand, five hundred seventy-three dollars and seventy cents. How would you write the price of the car as a number?

10) Tom read in the newspaper that a comic had sold for eighty-two dollars and sixty-seven cents. How would you write the amount as a number?

11) While house shopping Robin found a house for eighty-three thousand, eight hundred eighty dollars and seven cents. How would you write the cost of the house as a numeral?

12) To buy new uniforms for all its employees a company spent seven hundred ninety-nine thousand, five hundred seven dollars and seventy-seven cents. How would you write that cost as a number?

Answers

1. _____
2. _____
3. _____
4. _____
5. _____
6. _____
7. _____
8. _____
9. _____
10. _____
11. _____
12. _____

1-10	92	83	75	67	58	50	42	33	25	17
11-12	8	0								

Write each dollar amount in numeric form.

1) Three years ago a school spent nine hundred eight thousand, five hundred sixty-four dollars and twenty-one cents building a brand new facility. How would you write the cost of the new facility in numeric form?

2) Last year an airline company earned four hundred thirty-seven thousand, eight hundred sixty dollars and twenty-one cents in profit. How would you write their profit as a numeral?

3) At an appliance store for top of the line refrigerator it cost two thousand, eight hundred sixty-nine dollars and sixteen cents. How would you write the refrigerators cost in numeric form?

4) The cost to repair a bridge was six hundred twenty thousand eleven dollars and eighty-seven cents. How would you write the cost as a number?

5) At her garage sale Isabel made four hundred seventy-six dollars and thirty cents. How would you write the amount she made in numeric form?

6) For Luke and his friends to go to the movies it cost them twenty-five dollars and twenty cents. How would you write the amount in numeric form?

7) A charity raised two thousand, nine hundred ninety-six dollars and twenty-eight cents during their 'fun run'. How would you write the amount they raised in numeric form?

8) Jerry sold ninety-seven dollars and forty-five cents worth of chocolate for the school fundraiser. How would you write the amount he sold in numeric form?

9) Haley's dad bought a new car that cost three thousand, five hundred seventy-three dollars and seventy cents. How would you write the price of the car as a number?

10) Tom read in the newspaper that a comic had sold for eighty-two dollars and sixty-seven cents. How would you write the amount as a number?

11) While house shopping Robin found a house for eighty-three thousand, eight hundred eighty dollars and seven cents. How would you write the cost of the house as a numeral?

12) To buy new uniforms for all its employees a company spent seven hundred ninety-nine thousand, five hundred seven dollars and seventy-seven cents. How would you write that cost as a number?

Answers

1. **$908,564.21**
2. **$437,860.21**
3. **$2,869.16**
4. **$620,011.87**
5. **$476.30**
6. **$25.20**
7. **$2,996.28**
8. **$97.45**
9. **$3,573.70**
10. **$82.67**
11. **$83,880.07**
12. **$799,507.77**

1-10	92	83	75	67	58	50	42	33	25	17
11-12	8	0								

Word to Numeric with Money

Name:

Write each dollar amount in numeric form.

1) Will recycled the cans he had collected and earned himself twenty-two dollars and ninety-three cents. How would you write the amount he earned as a number?

2) Three years ago a school spent nine hundred twenty-nine thousand, four hundred eighty dollars and twenty-nine cents building a brand new facility. How would you write the cost of the new facility in numeric form?

3) Cody read in the newspaper that a comic had sold for twenty-one dollars and one cent. How would you write the amount as a number?

4) A charity raised two thousand, six hundred twenty-four dollars and ninety-four cents during their 'fun run'. How would you write the amount they raised in numeric form?

5) At an appliance store for top of the line refrigerator it cost one thousand, five hundred thirty-four dollars and thirty-four cents. How would you write the refrigerators cost in numeric form?

6) Dave went on a shopping spree and spent five hundred twenty-three dollars and sixteen cents at the toy store. How would you write the amount he spent as a numeral?

7) For Victor and his friends to go to the movies it cost them twenty dollars and seventy-seven cents. How would you write the amount in numeric form?

8) To buy new uniforms for all its employees a company spent eight hundred sixteen thousand, one hundred ninety-six dollars and thirteen cents. How would you write that cost as a number?

9) The cost to repair a bridge was one hundred forty-three thousand, four hundred five dollars and ninety-one cents. How would you write the cost as a number?

10) Luke bought a new TV on sale for five hundred sixty-five dollars and forty-eight cents. How would you write the price of the TV as a numeral?

11) While house shopping Rachel found a house for sixty-three thousand, four hundred seventy-six dollars and ninety-four cents. How would you write the cost of the house as a numeral?

12) Faye spent thirty-two dollars and forty-nine cents for new apps for her cell phone. How would you write the amount she spent as a numeral?

Answers

1. _____
2. _____
3. _____
4. _____
5. _____
6. _____
7. _____
8. _____
9. _____
10. _____
11. _____
12. _____

1-10	92	83	75	67	58	50	42	33	25	17
11-12	8	0								

Write each dollar amount in numeric form.

1) Will recycled the cans he had collected and earned himself twenty-two dollars and ninety-three cents. How would you write the amount he earned as a number?

2) Three years ago a school spent nine hundred twenty-nine thousand, four hundred eighty dollars and twenty-nine cents building a brand new facility. How would you write the cost of the new facility in numeric form?

3) Cody read in the newspaper that a comic had sold for twenty-one dollars and one cent. How would you write the amount as a number?

4) A charity raised two thousand, six hundred twenty-four dollars and ninety-four cents during their 'fun run'. How would you write the amount they raised in numeric form?

5) At an appliance store for top of the line refrigerator it cost one thousand, five hundred thirty-four dollars and thirty-four cents. How would you write the refrigerators cost in numeric form?

6) Dave went on a shopping spree and spent five hundred twenty-three dollars and sixteen cents at the toy store. How would you write the amount he spent as a numeral?

7) For Victor and his friends to go to the movies it cost them twenty dollars and seventy-seven cents. How would you write the amount in numeric form?

8) To buy new uniforms for all its employees a company spent eight hundred sixteen thousand, one hundred ninety-six dollars and thirteen cents. How would you write that cost as a number?

9) The cost to repair a bridge was one hundred forty-three thousand, four hundred five dollars and ninety-one cents. How would you write the cost as a number?

10) Luke bought a new TV on sale for five hundred sixty-five dollars and forty-eight cents. How would you write the price of the TV as a numeral?

11) While house shopping Rachel found a house for sixty-three thousand, four hundred seventy-six dollars and ninety-four cents. How would you write the cost of the house as a numeral?

12) Faye spent thirty-two dollars and forty-nine cents for new apps for her cell phone. How would you write the amount she spent as a numeral?

Answers

1. **$22.93**
2. **$929,480.29**
3. **$21.01**
4. **$2,624.94**
5. **$1,534.34**
6. **$523.16**
7. **$20.77**
8. **$816,196.13**
9. **$143,405.91**
10. **$565.48**
11. **$63,476.94**
12. **$32.49**

1-10	92	83	75	67	58	50	42	33	25	17
11-12	8	0								

Word to Numeric with Money

Name:

Write each dollar amount in numeric form.

1) Will went on a shopping spree and spent nine hundred seventy-six dollars and seventeen cents at the toy store. How would you write the amount he spent as a numeral?

2) Katie bought new clothes at the store and spent sixty-two dollars and twenty-seven cents. How would you write the amount she spent as a numeral?

3) Cody bought a new TV on sale for five hundred eighty-nine dollars and twenty-five cents. How would you write the price of the TV as a numeral?

4) Frank recycled the cans he had collected and earned himself ninety-five dollars and ninety-one cents. How would you write the amount he earned as a number?

5) Luke sold twenty-two dollars and ninety-five cents worth of chocolate for the school fundraiser. How would you write the amount he sold in numeric form?

6) Amy's dad bought a new car that cost four thousand, two hundred ninety-one dollars and ninety-seven cents. How would you write the price of the car as a number?

7) Olivia read online that a cell phone bill was five thousand, six hundred eighty-seven dollars and twenty-nine cents. How would you write the bill amount as a number?

8) Three years ago a school spent six hundred ninety-five thousand, seven hundred forty-six dollars and thirty cents building a brand new facility. How would you write the cost of the new facility in numeric form?

9) Vanessa's mom spent two hundred ninety dollars and eighty-six cents on new school supplies for her and her sisters. How would you write the amount she spent in numeric form?

10) Last year an airline company earned seven hundred forty-three thousand seventy-seven dollars and twenty-seven cents in profit. How would you write their profit as a numeral?

11) For Roger and his friends to go to the movies it cost them twenty-nine dollars and seventy-one cents. How would you write the amount in numeric form?

12) At her garage sale Emily made three hundred sixty-five dollars and twenty-one cents. How would you write the amount she made in numeric form?

Answers

1. _____
2. _____
3. _____
4. _____
5. _____
6. _____
7. _____
8. _____
9. _____
10. _____
11. _____
12. _____

1-10	92	83	75	67	58	50	42	33	25	17
11-12	8	0								

Write each dollar amount in numeric form.

1) Will went on a shopping spree and spent nine hundred seventy-six dollars and seventeen cents at the toy store. How would you write the amount he spent as a numeral?

2) Katie bought new clothes at the store and spent sixty-two dollars and twenty-seven cents. How would you write the amount she spent as a numeral?

3) Cody bought a new TV on sale for five hundred eighty-nine dollars and twenty-five cents. How would you write the price of the TV as a numeral?

4) Frank recycled the cans he had collected and earned himself ninety-five dollars and ninety-one cents. How would you write the amount he earned as a number?

5) Luke sold twenty-two dollars and ninety-five cents worth of chocolate for the school fundraiser. How would you write the amount he sold in numeric form?

6) Amy's dad bought a new car that cost four thousand, two hundred ninety-one dollars and ninety-seven cents. How would you write the price of the car as a number?

7) Olivia read online that a cell phone bill was five thousand, six hundred eighty-seven dollars and twenty-nine cents. How would you write the bill amount as a number?

8) Three years ago a school spent six hundred ninety-five thousand, seven hundred forty-six dollars and thirty cents building a brand new facility. How would you write the cost of the new facility in numeric form?

9) Vanessa's mom spent two hundred ninety dollars and eighty-six cents on new school supplies for her and her sisters. How would you write the amount she spent in numeric form?

10) Last year an airline company earned seven hundred forty-three thousand seventy-seven dollars and twenty-seven cents in profit. How would you write their profit as a numeral?

11) For Roger and his friends to go to the movies it cost them twenty-nine dollars and seventy-one cents. How would you write the amount in numeric form?

12) At her garage sale Emily made three hundred sixty-five dollars and twenty-one cents. How would you write the amount she made in numeric form?

Answers

1. **$976.17**
2. **$62.27**
3. **$589.25**
4. **$95.91**
5. **$22.95**
6. **$4,291.97**
7. **$5,687.29**
8. **$695,746.30**
9. **$290.86**
10. **$743,077.27**
11. **$29.71**
12. **$365.21**

1-10	92	83	75	67	58	50	42	33	25	17
11-12	8	0								

Word to Numeric with Money

Name:

Write each dollar amount in numeric form.

1) Last year the owner of a pizza store made sixty-nine thousand, five hundred fifty-five dollars and sixty-four cents. How would you write that amount as a numeral?

2) Dave sold twenty-six dollars and thirty-six cents worth of chocolate for the school fundraiser. How would you write the amount he sold in numeric form?

3) To buy new uniforms for all its employees a company spent nine hundred eighty-five thousand, six hundred thirty-six dollars and eighty-seven cents. How would you write that cost as a number?

4) The cost to repair a bridge was three hundred thirty-five thousand, nine hundred twenty-six dollars and ten cents. How would you write the cost as a number?

5) At an appliance store for top of the line refrigerator it cost two thousand, five hundred twenty-two dollars and sixty-nine cents. How would you write the refrigerators cost in numeric form?

6) Adam bought a new TV on sale for five hundred thirty-seven dollars and fifty-two cents. How would you write the price of the TV as a numeral?

7) Henry went on a shopping spree and spent four hundred thirty-seven dollars and thirty-eight cents at the toy store. How would you write the amount he spent as a numeral?

8) Lana's mom spent eight hundred thirty-eight dollars and five cents on new school supplies for her and her sisters. How would you write the amount she spent in numeric form?

9) A charity raised three thousand, eight hundred eighty-five dollars and seventy-eight cents during their 'fun run'. How would you write the amount they raised in numeric form?

10) Last year an airline company earned five hundred twenty-two thousand, seven hundred four dollars and sixty-two cents in profit. How would you write their profit as a numeral?

11) Kaleb read in the newspaper that a comic had sold for sixty-one dollars and seventy-five cents. How would you write the amount as a number?

12) Vanessa read online that a cell phone bill was one thousand, one hundred twenty-two dollars and seventy-five cents. How would you write the bill amount as a number?

Answers

1. _____
2. _____
3. _____
4. _____
5. _____
6. _____
7. _____
8. _____
9. _____
10. _____
11. _____
12. _____

1-10	92	83	75	67	58	50	42	33	25	17
11-12	8	0								

Word to Numeric with Money

Name: **Answer Key**

Write each dollar amount in numeric form.

1) Last year the owner of a pizza store made sixty-nine thousand, five hundred fifty-five dollars and sixty-four cents. How would you write that amount as a numeral?

2) Dave sold twenty-six dollars and thirty-six cents worth of chocolate for the school fundraiser. How would you write the amount he sold in numeric form?

3) To buy new uniforms for all its employees a company spent nine hundred eighty-five thousand, six hundred thirty-six dollars and eighty-seven cents. How would you write that cost as a number?

4) The cost to repair a bridge was three hundred thirty-five thousand, nine hundred twenty-six dollars and ten cents. How would you write the cost as a number?

5) At an appliance store for top of the line refrigerator it cost two thousand, five hundred twenty-two dollars and sixty-nine cents. How would you write the refrigerators cost in numeric form?

6) Adam bought a new TV on sale for five hundred thirty-seven dollars and fifty-two cents. How would you write the price of the TV as a numeral?

7) Henry went on a shopping spree and spent four hundred thirty-seven dollars and thirty-eight cents at the toy store. How would you write the amount he spent as a numeral?

8) Lana's mom spent eight hundred thirty-eight dollars and five cents on new school supplies for her and her sisters. How would you write the amount she spent in numeric form?

9) A charity raised three thousand, eight hundred eighty-five dollars and seventy-eight cents during their 'fun run'. How would you write the amount they raised in numeric form?

10) Last year an airline company earned five hundred twenty-two thousand, seven hundred four dollars and sixty-two cents in profit. How would you write their profit as a numeral?

11) Kaleb read in the newspaper that a comic had sold for sixty-one dollars and seventy-five cents. How would you write the amount as a number?

12) Vanessa read online that a cell phone bill was one thousand, one hundred twenty-two dollars and seventy-five cents. How would you write the bill amount as a number?

Answers

1. **$69,555.64**
2. **$26.36**
3. **$985,636.87**
4. **$335,926.10**
5. **$2,522.69**
6. **$537.52**
7. **$437.38**
8. **$838.05**
9. **$3,885.78**
10. **$522,704.62**
11. **$61.75**
12. **$1,122.75**

1-10	92	83	75	67	58	50	42	33	25	17
11-12	8	0								

Write each dollar amount in numeric form.

1) A charity raised six thousand, six hundred sixty dollars and forty-seven cents during their 'fun run'. How would you write the amount they raised in numeric form?

2) Last year an airline company earned one hundred twenty-four thousand, two hundred fifty-six dollars and seventeen cents in profit. How would you write their profit as a numeral?

3) Last year the owner of a pizza store made twenty-one thousand, one hundred ninety-six dollars and ninety-five cents. How would you write that amount as a numeral?

4) At an appliance store for top of the line refrigerator it cost four thousand, five hundred six dollars and forty-three cents. How would you write the refrigerators cost in numeric form?

5) Roger sold seventy-two dollars and sixty-eight cents worth of chocolate for the school fundraiser. How would you write the amount he sold in numeric form?

6) Three years ago a school spent one hundred forty-six thousand, nine hundred sixty-nine dollars and eighty-five cents building a brand new facility. How would you write the cost of the new facility in numeric form?

7) Tom went on a shopping spree and spent one hundred eighty-two dollars and forty-four cents at the toy store. How would you write the amount he spent as a numeral?

8) George recycled the cans he had collected and earned himself seventy-four dollars and sixty-three cents. How would you write the amount he earned as a number?

9) The cost to repair a bridge was nine hundred eighty-six thousand, eight hundred fifty dollars and thirty-nine cents. How would you write the cost as a number?

10) For John and his friends to go to the movies it cost them sixty-two dollars and twenty-one cents. How would you write the amount in numeric form?

11) Isabel's mom spent nine hundred sixty-nine dollars and three cents on new school supplies for her and her sisters. How would you write the amount she spent in numeric form?

12) Gwen bought new clothes at the store and spent thirty-eight dollars and thirty-seven cents. How would you write the amount she spent as a numeral?

Answers

1. _____
2. _____
3. _____
4. _____
5. _____
6. _____
7. _____
8. _____
9. _____
10. _____
11. _____
12. _____

1-10	92	83	75	67	58	50	42	33	25	17
11-12	8	0								

Write each dollar amount in numeric form.

1) A charity raised six thousand, six hundred sixty dollars and forty-seven cents during their 'fun run'. How would you write the amount they raised in numeric form?

2) Last year an airline company earned one hundred twenty-four thousand, two hundred fifty-six dollars and seventeen cents in profit. How would you write their profit as a numeral?

3) Last year the owner of a pizza store made twenty-one thousand, one hundred ninety-six dollars and ninety-five cents. How would you write that amount as a numeral?

4) At an appliance store for top of the line refrigerator it cost four thousand, five hundred six dollars and forty-three cents. How would you write the refrigerators cost in numeric form?

5) Roger sold seventy-two dollars and sixty-eight cents worth of chocolate for the school fundraiser. How would you write the amount he sold in numeric form?

6) Three years ago a school spent one hundred forty-six thousand, nine hundred sixty-nine dollars and eighty-five cents building a brand new facility. How would you write the cost of the new facility in numeric form?

7) Tom went on a shopping spree and spent one hundred eighty-two dollars and forty-four cents at the toy store. How would you write the amount he spent as a numeral?

8) George recycled the cans he had collected and earned himself seventy-four dollars and sixty-three cents. How would you write the amount he earned as a number?

9) The cost to repair a bridge was nine hundred eighty-six thousand, eight hundred fifty dollars and thirty-nine cents. How would you write the cost as a number?

10) For John and his friends to go to the movies it cost them sixty-two dollars and twenty-one cents. How would you write the amount in numeric form?

11) Isabel's mom spent nine hundred sixty-nine dollars and three cents on new school supplies for her and her sisters. How would you write the amount she spent in numeric form?

12) Gwen bought new clothes at the store and spent thirty-eight dollars and thirty-seven cents. How would you write the amount she spent as a numeral?

Answers

1. **$6,660.47**
2. **$124,256.17**
3. **$21,196.95**
4. **$4,506.43**
5. **$72.68**
6. **$146,969.85**
7. **$182.44**
8. **$74.63**
9. **$986,850.39**
10. **$62.21**
11. **$969.03**
12. **$38.37**

1-10	92	83	75	67	58	50	42	33	25	17
11-12	8	0								

Word to Numeric with Money

Name:

Write each dollar amount in numeric form.

1) While house shopping Gwen found a house for thirty-three thousand, two hundred five dollars and ninety-three cents. How would you write the cost of the house as a numeral?

2) Roger went on a shopping spree and spent seven hundred fifty-nine dollars and thirty-seven cents at the toy store. How would you write the amount he spent as a numeral?

3) At her garage sale Rachel made three hundred forty dollars and ninety cents. How would you write the amount she made in numeric form?

4) Nancy's mom spent five hundred eighty-five dollars and eighty cents on new school supplies for her and her sisters. How would you write the amount she spent in numeric form?

5) The cost to repair a bridge was three hundred sixty-eight thousand, two hundred seventy-eight dollars and ninety-nine cents. How would you write the cost as a number?

6) At an appliance store for top of the line refrigerator it cost six thousand, eight hundred ninety-seven dollars and forty-four cents. How would you write the refrigerators cost in numeric form?

7) Janet bought new clothes at the store and spent eighteen dollars and ninety-three cents. How would you write the amount she spent as a numeral?

8) Last year the owner of a pizza store made forty-nine thousand, seven hundred twenty-one dollars and eighty-seven cents. How would you write that amount as a numeral?

9) Bianca's dad bought a new car that cost two thousand, four hundred thirty dollars and four cents. How would you write the price of the car as a number?

10) Sarah spent sixty dollars and twelve cents for new apps for her cell phone. How would you write the amount she spent as a numeral?

11) To buy new uniforms for all its employees a company spent one hundred sixty thousand, six hundred twenty dollars and eighty-five cents. How would you write that cost as a number?

12) Kaleb sold fifty-six dollars and thirty cents worth of chocolate for the school fundraiser. How would you write the amount he sold in numeric form?

Answers

1. _____
2. _____
3. _____
4. _____
5. _____
6. _____
7. _____
8. _____
9. _____
10. _____
11. _____
12. _____

1-10	92	83	75	67	58	50	42	33	25	17
11-12	8	0								

Word to Numeric with Money

Name: **Answer Key**

Write each dollar amount in numeric form.

1) While house shopping Gwen found a house for thirty-three thousand, two hundred five dollars and ninety-three cents. How would you write the cost of the house as a numeral?

2) Roger went on a shopping spree and spent seven hundred fifty-nine dollars and thirty-seven cents at the toy store. How would you write the amount he spent as a numeral?

3) At her garage sale Rachel made three hundred forty dollars and ninety cents. How would you write the amount she made in numeric form?

4) Nancy's mom spent five hundred eighty-five dollars and eighty cents on new school supplies for her and her sisters. How would you write the amount she spent in numeric form?

5) The cost to repair a bridge was three hundred sixty-eight thousand, two hundred seventy-eight dollars and ninety-nine cents. How would you write the cost as a number?

6) At an appliance store for top of the line refrigerator it cost six thousand, eight hundred ninety-seven dollars and forty-four cents. How would you write the refrigerators cost in numeric form?

7) Janet bought new clothes at the store and spent eighteen dollars and ninety-three cents. How would you write the amount she spent as a numeral?

8) Last year the owner of a pizza store made forty-nine thousand, seven hundred twenty-one dollars and eighty-seven cents. How would you write that amount as a numeral?

9) Bianca's dad bought a new car that cost two thousand, four hundred thirty dollars and four cents. How would you write the price of the car as a number?

10) Sarah spent sixty dollars and twelve cents for new apps for her cell phone. How would you write the amount she spent as a numeral?

11) To buy new uniforms for all its employees a company spent one hundred sixty thousand, six hundred twenty dollars and eighty-five cents. How would you write that cost as a number?

12) Kaleb sold fifty-six dollars and thirty cents worth of chocolate for the school fundraiser. How would you write the amount he sold in numeric form?

Answers

1. **$33,205.93**
2. **$759.37**
3. **$340.90**
4. **$585.80**
5. **$368,278.99**
6. **$6,897.44**
7. **$18.93**
8. **$49,721.87**
9. **$2,430.04**
10. **$60.12**
11. **$160,620.85**
12. **$56.30**

1-10	92	83	75	67	58	50	42	33	25	17
11-12	8	0								